e-z theory: Semibreves & Crotchets 2

In these exercises you will learn about note values and how they work.

1 In the last worksheet, we learned that a semibreve

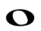

has the same value as 4 crotchets.

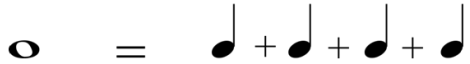

2 Musical Maths

On the staves below, write out a line of semibreves and crotchets that adds up to:
(Note: We are counting in *crotchet* beats)

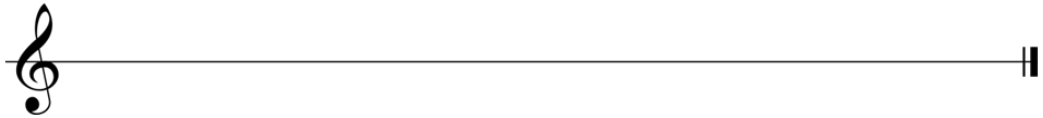

12 beats in total:

8 beats in total:

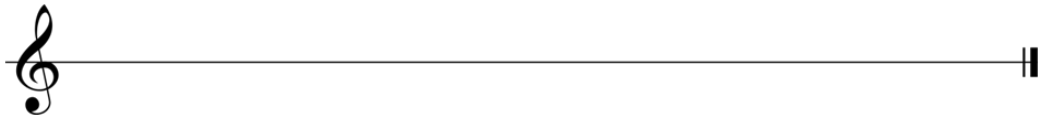

16 beats in total:

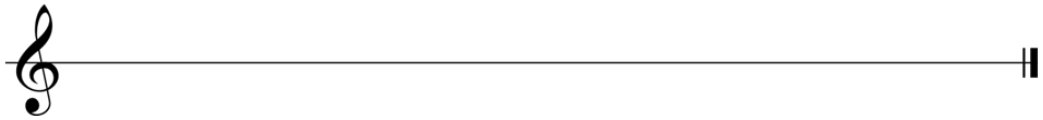

MusicTeachers.co.uk 2013

20 beats in total

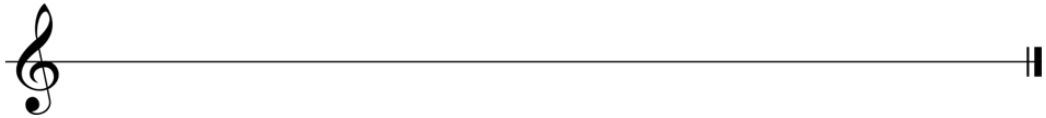

15 beats in total

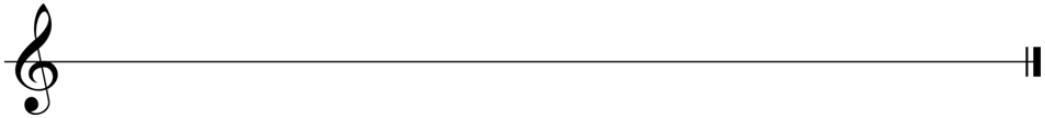

8 beats in total

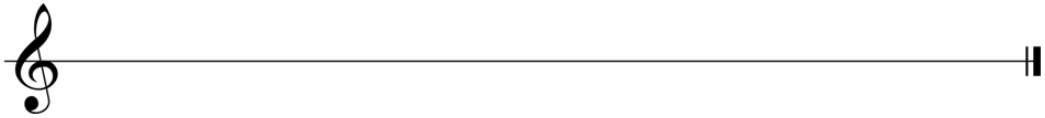

3 How many beats in total?

Count up the number of crotchet beats in each **bar** in the lines below and write the number in the box underneath.

Be careful to look for the **bar lines**.

1.

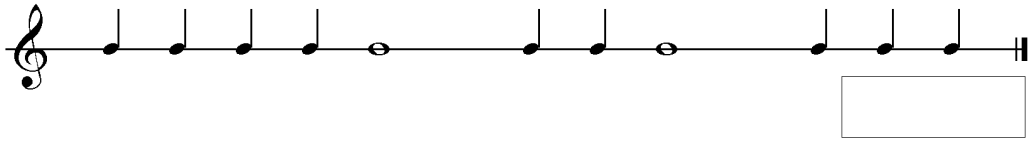

2.

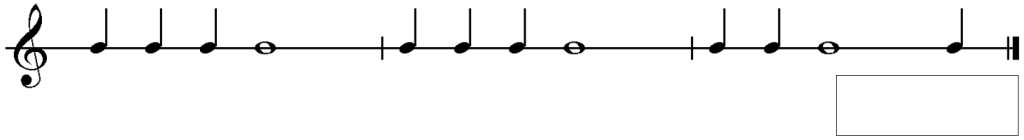

MusicTeachers.co.uk 2013

3.

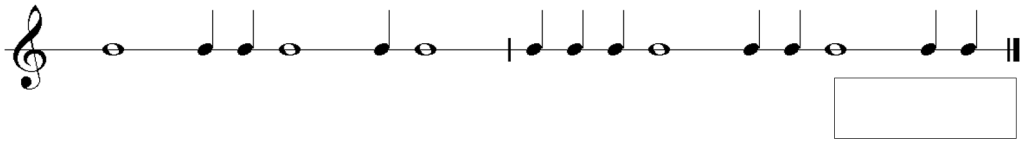

4.

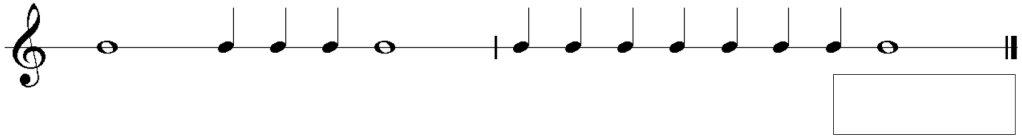

5.

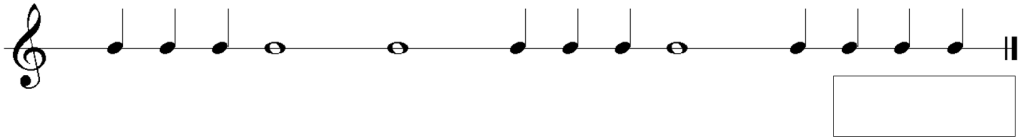

6.

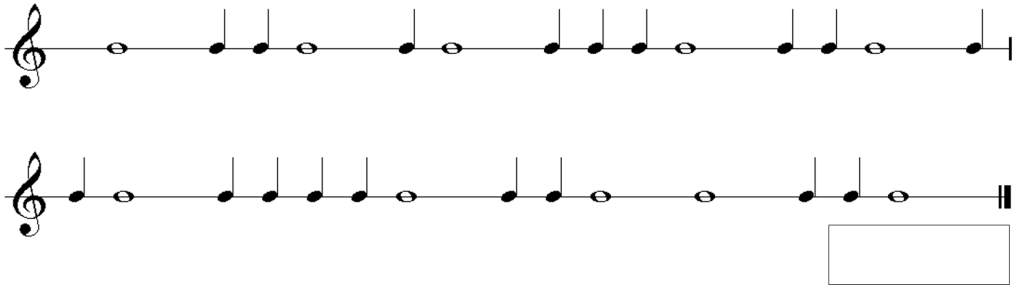

7.

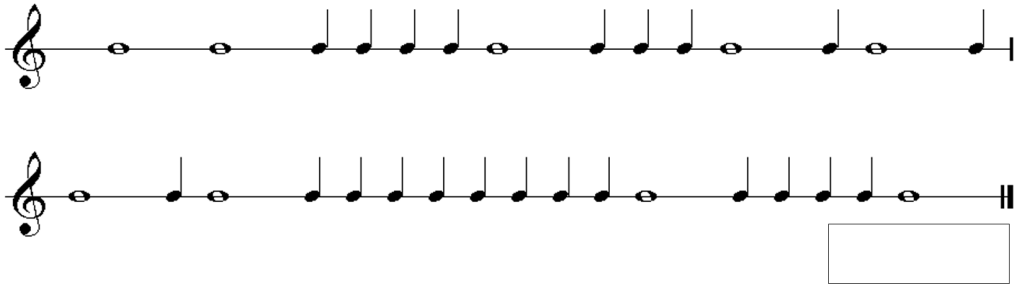

MusicTeachers.co.uk 2013